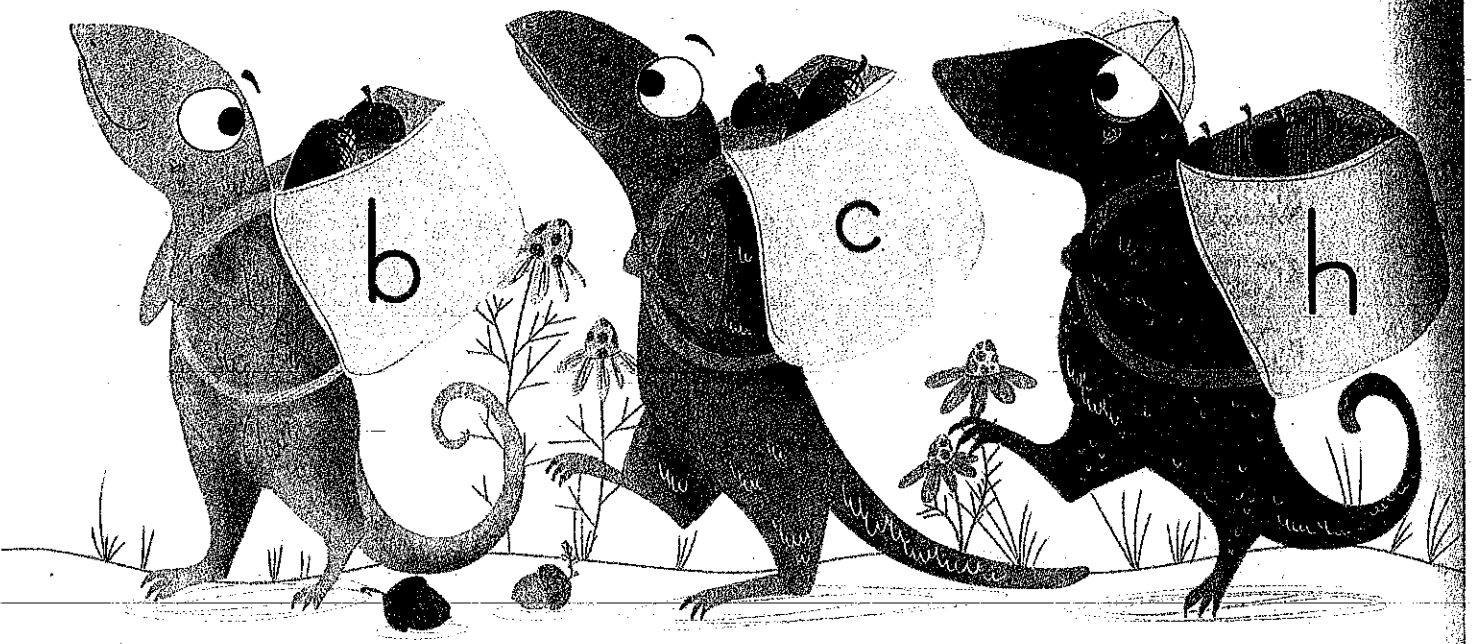

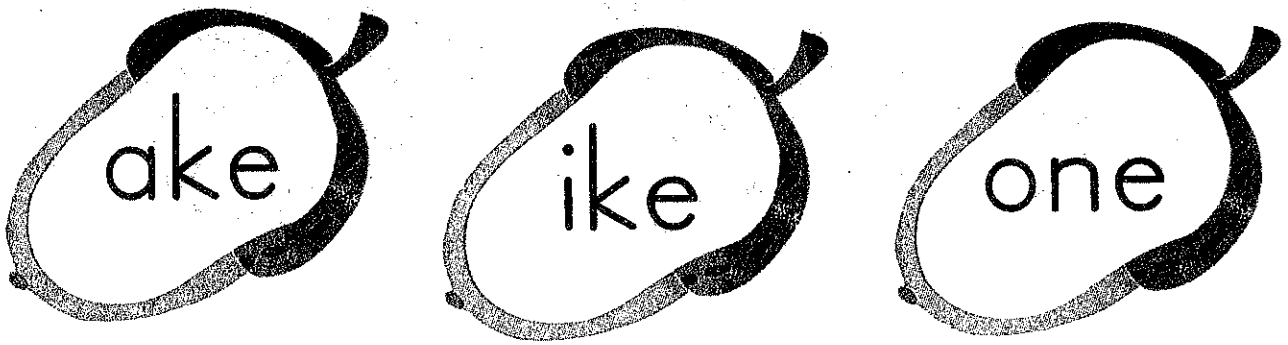

Use the letters in the picture to make words.

1. _____

2. _____

3. _____

4. _____

5. _____

6. _____

©Curriculum Associates, LLC Copying is not permitted.

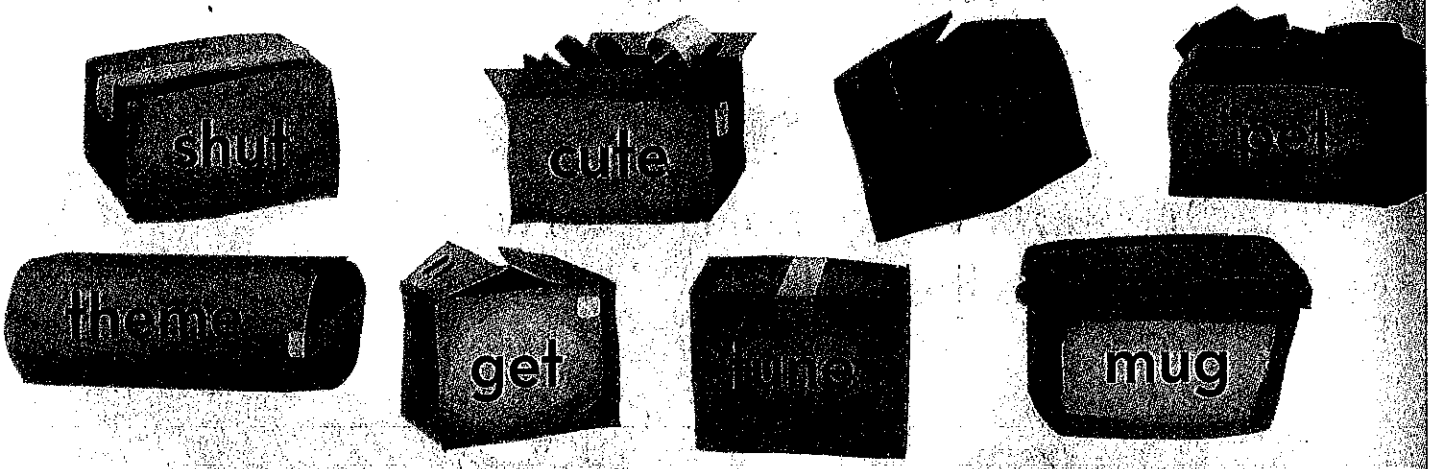

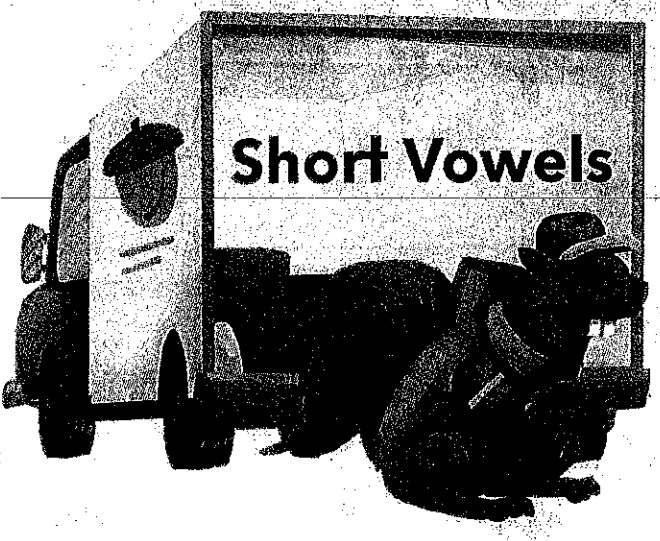

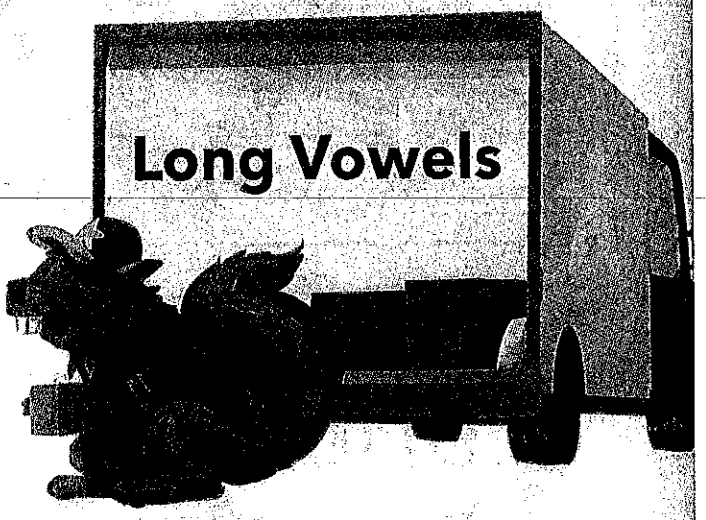

Sort the words! Write each word where it belongs.

1. _____

2. _____

3. _____

4. _____

5. _____

6. _____

7. _____

8. _____

©Curriculum Associates, LLC Copying is not permitted.

Write **a**, **i**, or **u** to complete each word.

1.

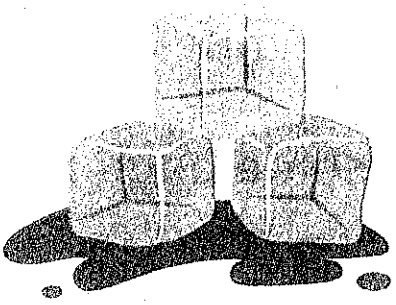

__ce c__bes

2.

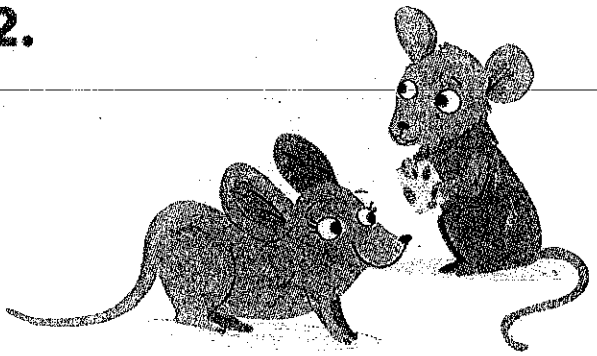

m__ce

3.

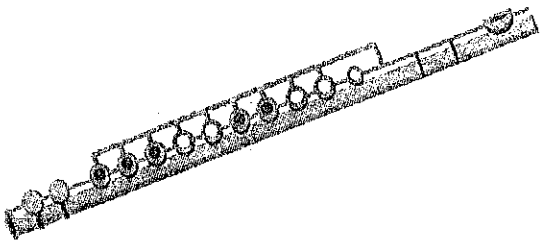

fl__te

4.

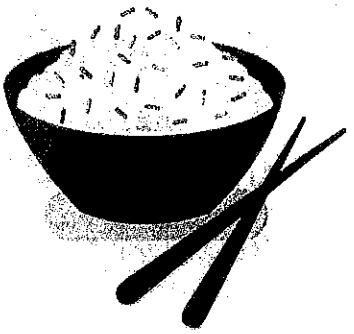

r__ce

5.

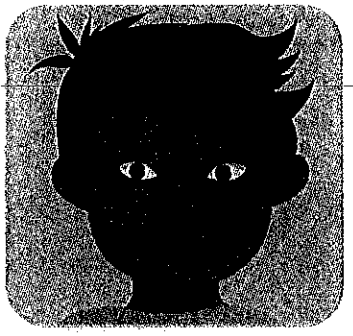

f__ce

6.

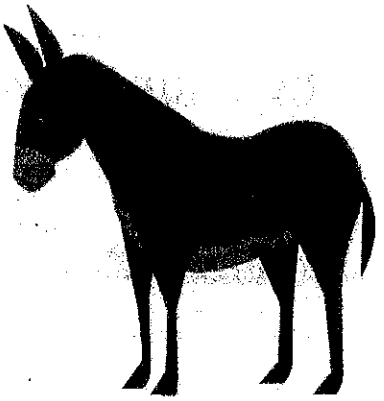

m__le

©Curriculum Associates, LLC. Copying is not permitted.

Circle and write the word that names each picture.

1. 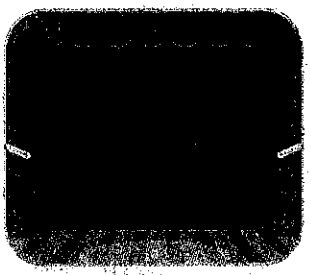

stay
stage
sail

4. 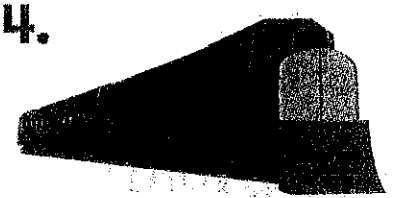

trace
train
tray

2. 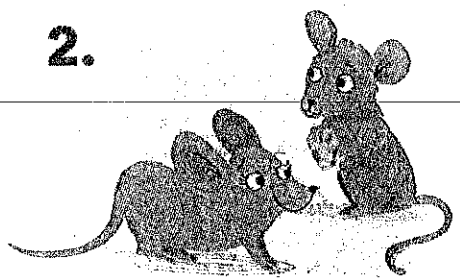

rice
ice
mice

5. 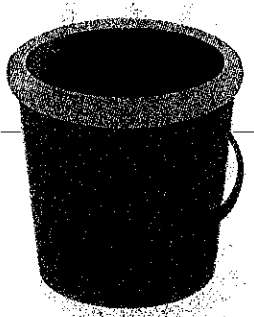

page
pay
pail

3. 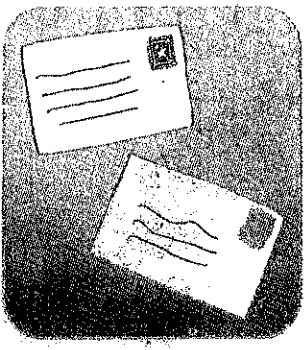

mile
may
mail

6. 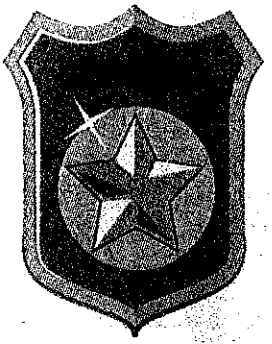

bait
bay
badge

©Curriculum Associates, LLC Copying is not permitted.

UNIT REVIEW

Solve the problems.

1 Add.

17 + 50 = _____

1	2	3	4	5	6	7	8	9	10
11	12	13	14	15	16	17	18	19	20
21	22	23	24	25	26	27	28	29	30
31	32	33	34	35	36	37	38	39	40
41	42	43	44	45	46	47	48	49	50
51	52	53	54	55	56	57	58	59	60
61	62	63	64	65	66	67	68	69	70
71	72	73	74	75	76	77	78	79	80
81	82	83	84	85	86	87	88	89	90
91	92	93	94	95	96	97	98	99	100

2 Subtract.

90 − 20 = _____

3

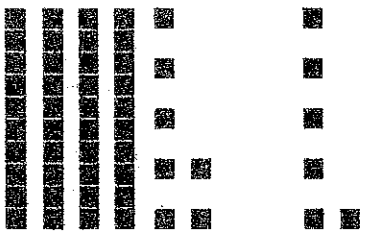

47 + 6 = _____

©Curriculum Associates, LLC Copying is not permitte

4 There are 31 fish.
54 more fish join them.
How many fish are there now?

There are _____ fish now.

5 Find 65 + 2. Circle.

63 67 85

6 Find 48 + 27.

48 + 27 = _____

©Curriculum Associates, LLC Copying is not permitted.

Name:_____ Date:_____

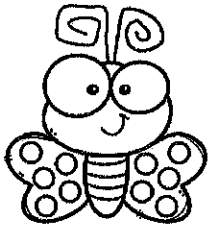

I KNOW IT'S SPRING WHEN...

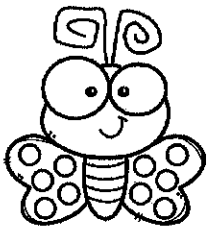

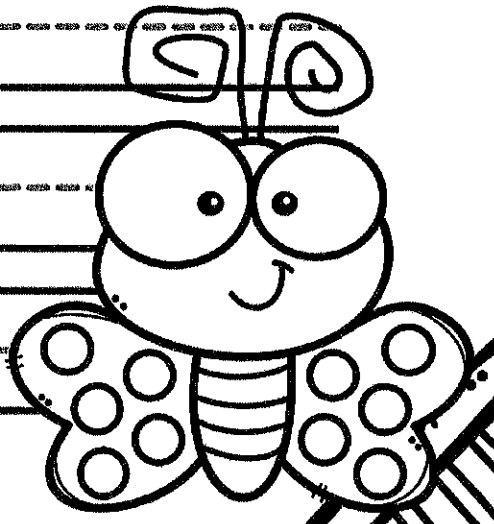

Illustrate your writing:

©Learning Lattes & Literacy 2023

Name:

Map Skills

Date:

SOL K.4, K.5, K.6, 1.5

1.

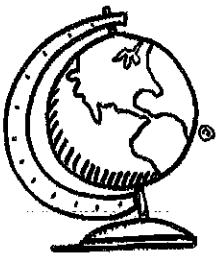

Put a circle around the globe.
2.

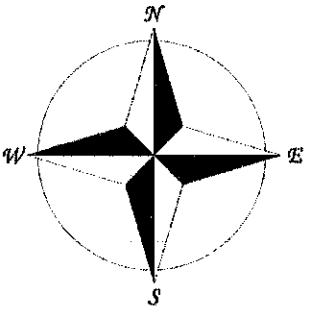

Put a square around the map.
3.

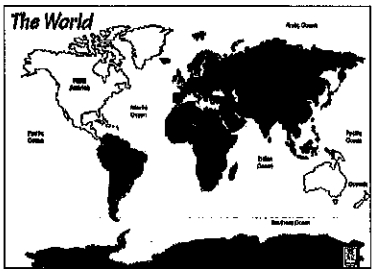

Draw an X on the Compass Rose

4.

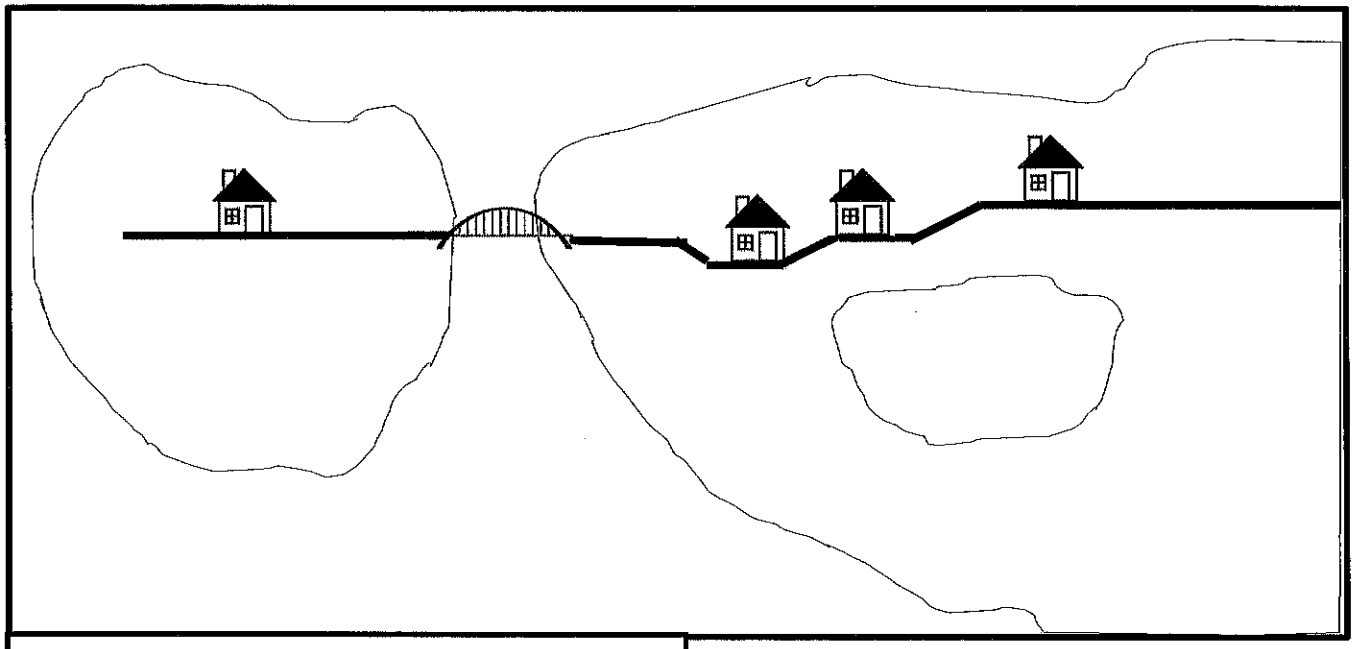

Color the water blue
5. Color the land green

Key

House 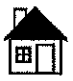

Building 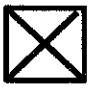

Forest 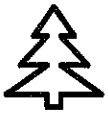

Bridge 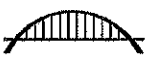

6. Use the key to add 1 building
7. Use the key to add a forest near the lake.

© Amanda the Teacher 2020

Name:

Map Skills

Date:

SOL K.4, K.5, K.6, 1.5

8. Fill in the Compass Rose:

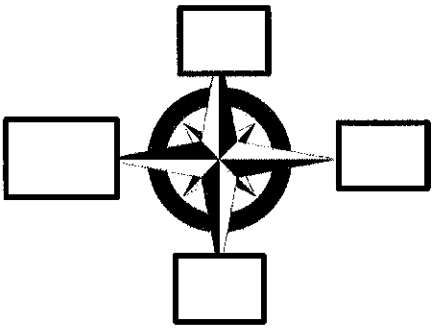

Green City

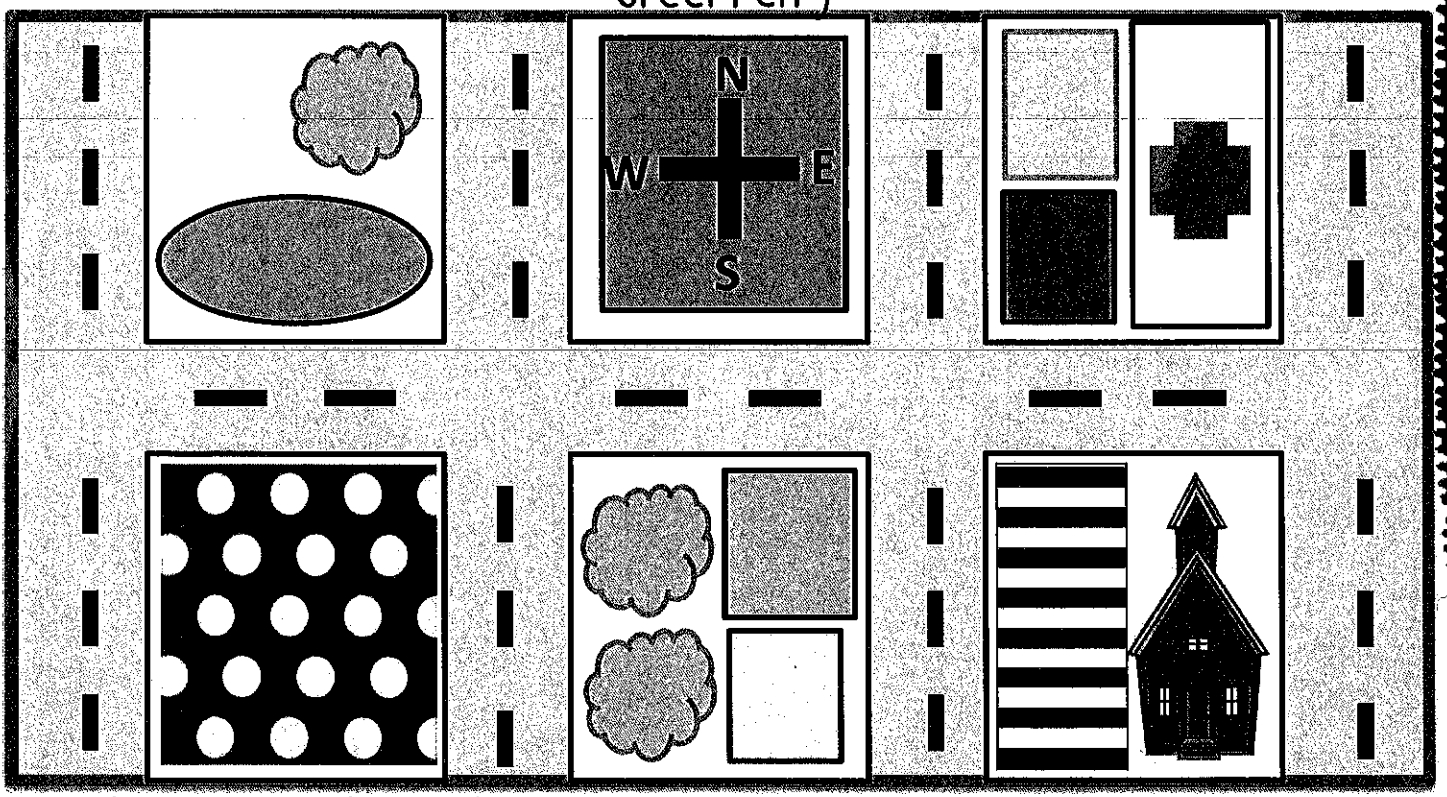

9. What is South of the Hospital?

10. What is North of the Store?

11.

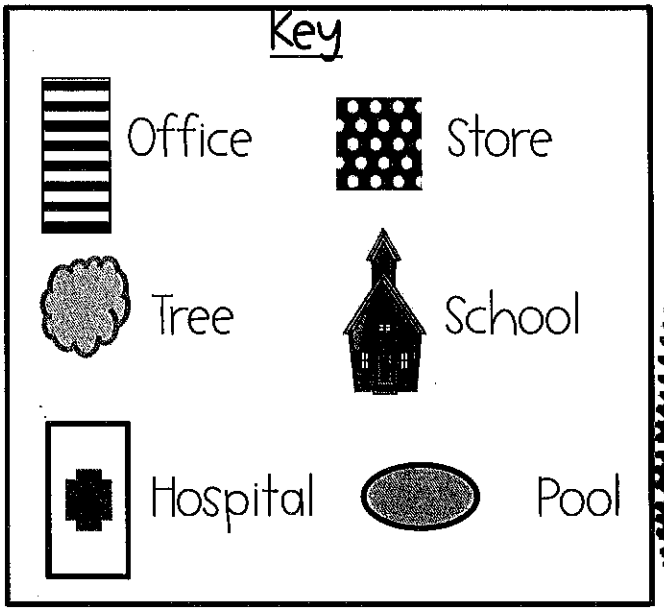

What is West of the School?

Made by: Amanda the Teacher